SURAJ
SCHOOL

GRADE 2

HOLIDAY HOMEWORK

SESSION: 2025-26

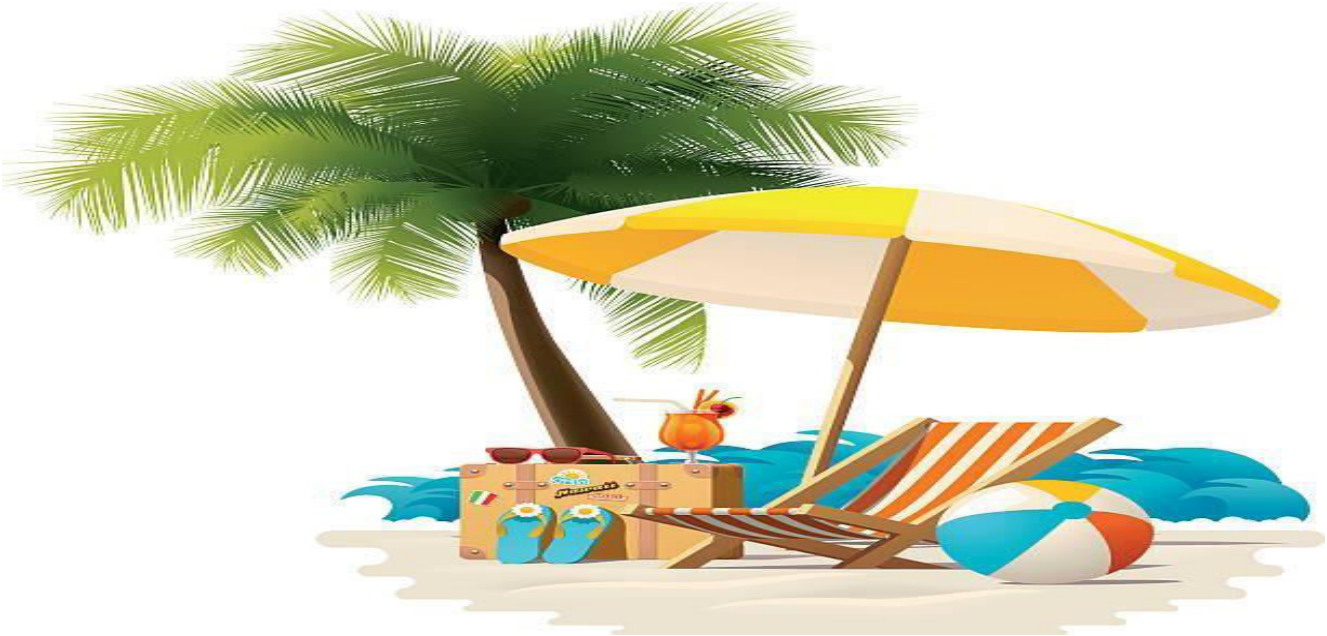

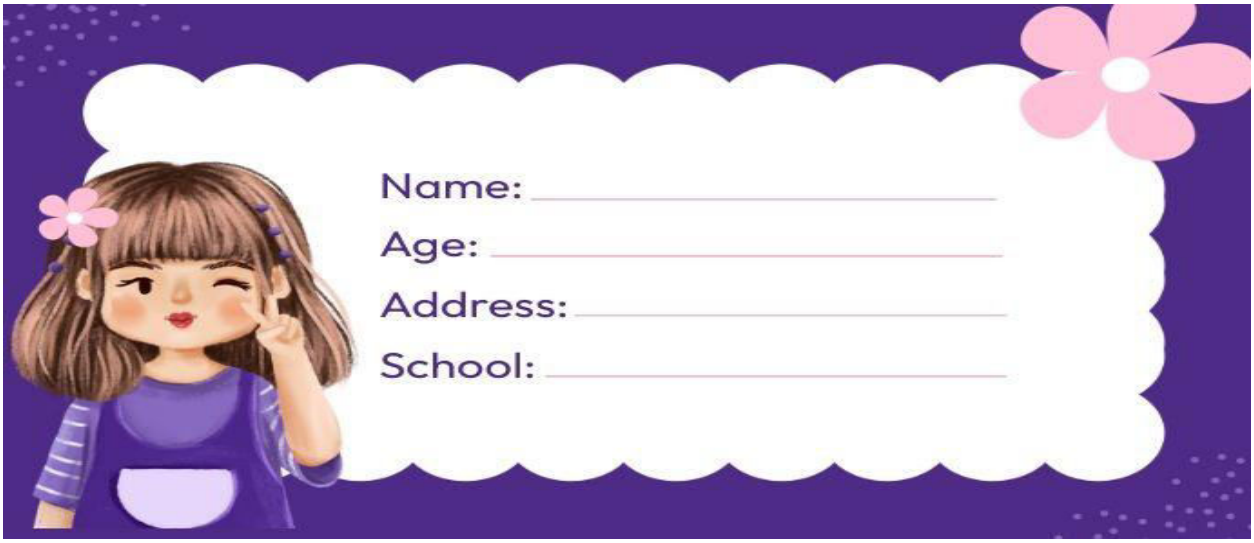

Dear Parents,

Holidays are special breaks from our everyday schedules, and we all eagerly await them. Finally, the much-awaited summer vacations are here! The hot, windy days of April and May make us all excited for this long break, a time to relax and have fun.

It’s a great time for you to cherish the little joys of your child. It's important to limit screen time and supervise the channels your child watches. Provide valuable guidance and spend quality time with them. Make these holidays memorable by creating a nurturing and stimulating environment at home that is full of fun, excitement, and learning. Here are a few suggestions for parents:

- Engage in meaningful conversations every day.
- Read a variety of storybooks.
- Assign small household responsibilities to help them become independent.
- Teach them the importance of moral values in their lives.
- Participate in various indoor games with them.
  While it's crucial to take breaks and have fun, it's equally important to keep learning. Find a balance between work and play, and let your child grow along the way.

  The objective of holiday homework is to empower our students to work independently and enhance their academic abilities. Please take note:
- Prepare a systematic timetable and follow it religiously from the very first day.
- Allow them to complete their homework on their own under your guidance.
- Remember to capture the fun moments while engaging in the given activities and paste the corresponding pictures in your album!.
- Encourage them to dedicate some time each day to writing one page of English in a separate notebook to enhance their handwriting skills.
- Encourage them to choose two new words from their daily conversations and write them down in their notebook.

"Great Communication begins with Connection."

Dear Parents,

Summer vacations is the most appropriate time to develop a wonderful bond with the child and enhance the speaking skills of the child along with basic mannerisms. Encourage your ward to use the following statements in daily conversations

- Greet elders by saying Good Morning/ Good Evening
- May I go out to play?
- Can I invite my friends to spend the evening together?
- Hello papa, how are you feeling today?
- Mumma, how can I help you in household work?
- What did you do over the weekend?
- Say SORRY - When you make a mistake or accidentally hurt someone's feelings.
- Say THANK YOU - When someone does something kind or helpful for you.
- When someone gives you a gift or does something thoughtful.

FAMILY TIME ACTIVITY - Sing in the car during the trip.

Use trips in the car as opportunities to sing together and to teach the children new songs. Even if you can't sing in tune the kids will still love singing with you.

What you need: - Time in the Car

What to Do: So often, time in the car with children turns into squabble time on the back seat. Singing is great for Language development, for developing children's sense of rhythm and for developing their memories. Begin with simple nursery rhymes with your younger child and then sing some of the songs they are learning at School.

FUN FACT

Where Does Chewing Gum Come From?

The native people of the Yucatán Peninsula in Mexico chewed the first gum. It was tasteless rubber and was made by boiling down and hardening the white sap, called chicle, of the sapodilla tree. Later this practice spread to the United States, where gum was chewed as early as 1864. With the addition of flavouring and fragrance, chewing gum became popular around the world.

WORLD ENVIORNMENT DAY

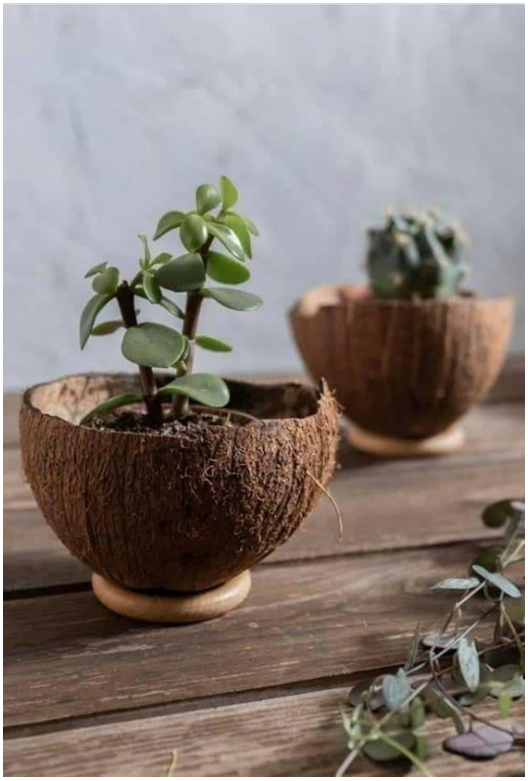

Instructions to follow:

1) Save the shell of Coconut for your Environment day activity.
2) Guardians will help you cut it into half.
3) Fill it up with soil, sow your favourite seeds, Soya bean/chickpea/wildflower/red chilli/garlic into it.
4) Water it daily and watch it grow.
5) Do not forget to give it a name of your choice.

FATHER'S DAY

Celebrate Father's Day by making your dad feel special! You can bake a special cake together. Spending quality time and showing appreciation are the best gifts you can give. Don't forget to give him a big hug and tell him how much you love him!

Follow the simple recipe to make a delicious treat he'll love.

Biscuit Cake

Ingredients needed: Marie biscuits, sugar, butter, milk, chocolate sauce to garnish.

Recipe:

* Blend 10 Marie biscuits in a grinder to get a fine powder.
* In a bowl, add powdered biscuits, chocolate sauce to your liking, half cup milk, 4- 5 tablespoons of sugar and 2 tablespoons of butter. Mix these ingredients well with a whisker.

* Put this mixture in a baking tray and let it sit.
* Deep freeze it for 20 to 25 minutes and then transfer it to the refrigerator for about one hour or so.
* Cut it into pieces, sprinkle some powdered sugar and serve cold.

TAKE PICTURES WITH YOUR FATHER WHILE DOING THE ACTIVITY.

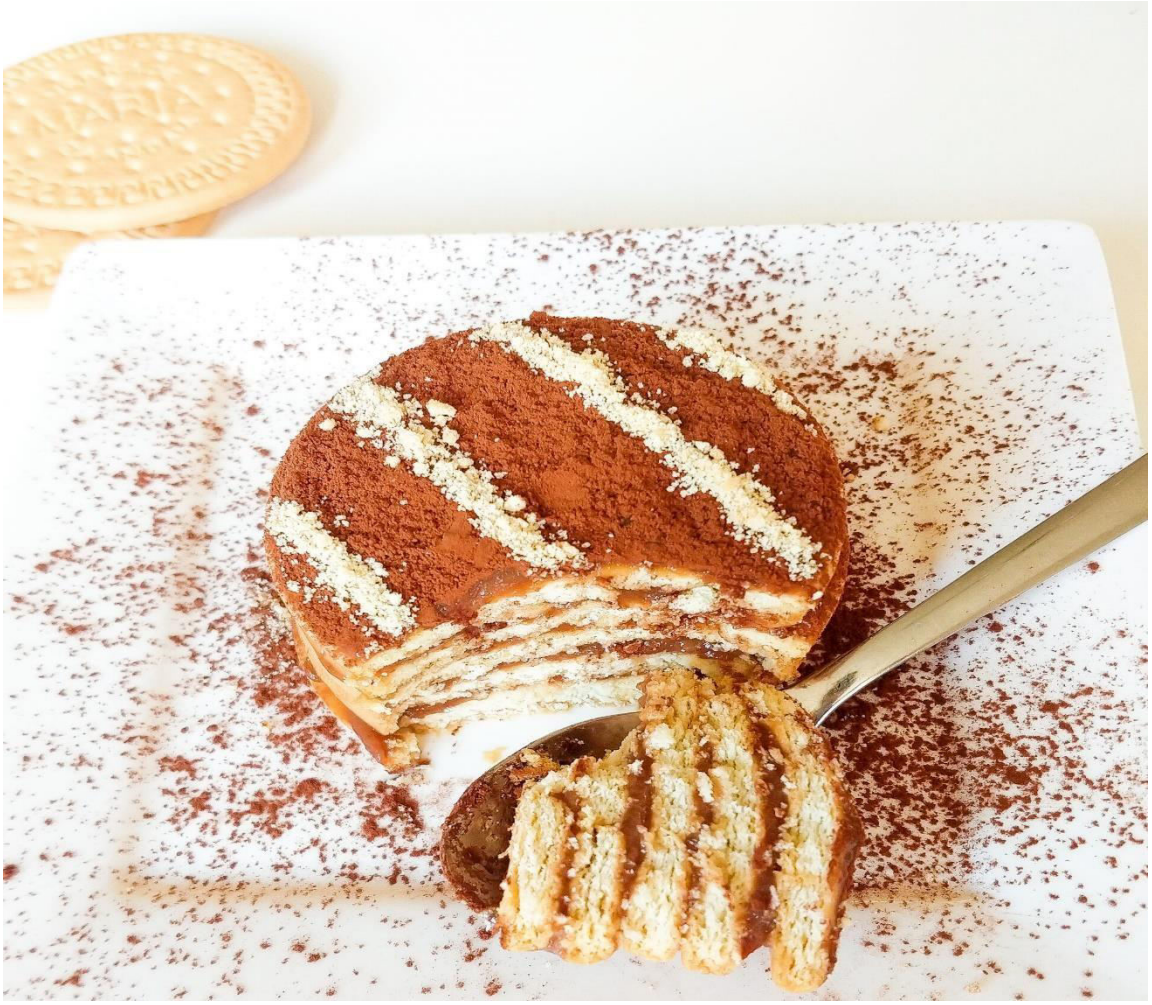

YOGA DAY

Yoga Day is the perfect opportunity to have fun while getting healthy. Let's explore some exciting ways you can enjoy yoga and become strong, flexible, and creative!

So, on Yoga Day, let's celebrate by moving, stretching, and breathing together. Enjoy expressing yourself through yoga! Try out some playful animal poses like Kite, Water fall, Rag Doll, Wind Mill , Cobra and Chair to add an extra layer of fun to your practice.

KITE

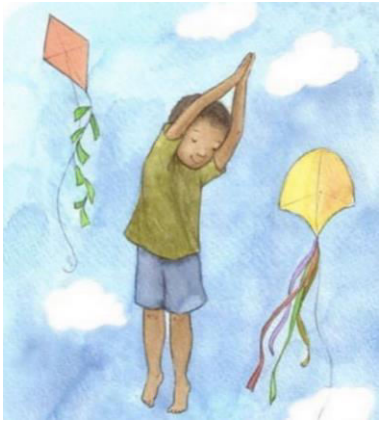

WATER FALL

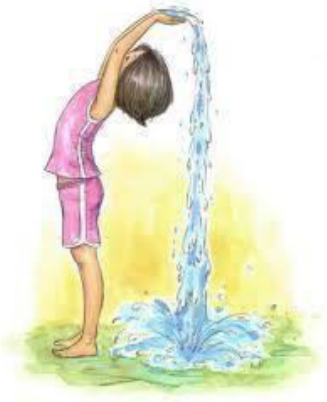

RAG DOLL.

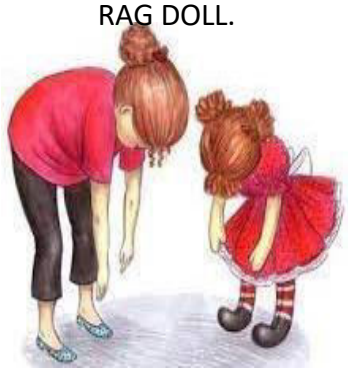

WIND MILL

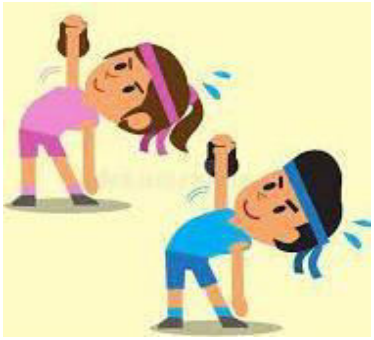

CHAIR

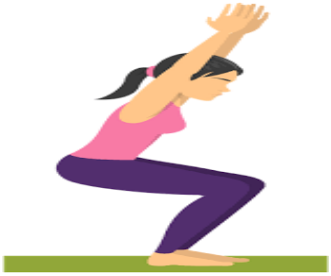

COBRA

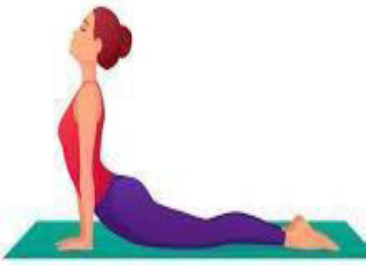

Click the pictures and paste in your scrap book.

PROJECT WORK

Create a Piggy Bank and a Land transport model using best out of waste materials. This can be a fun and eco-friendly project. Here are some ideas and resources for inspiration.

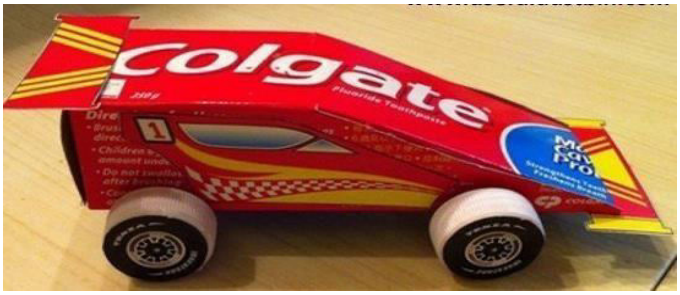

CAR

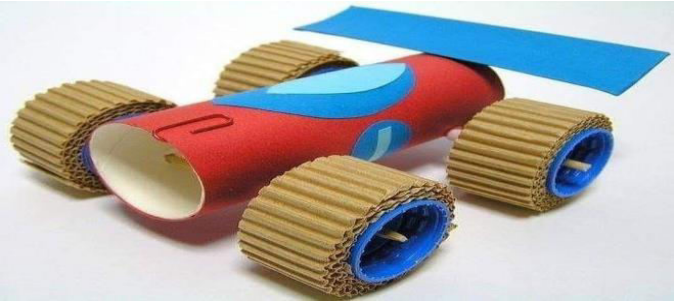

RACING CAR

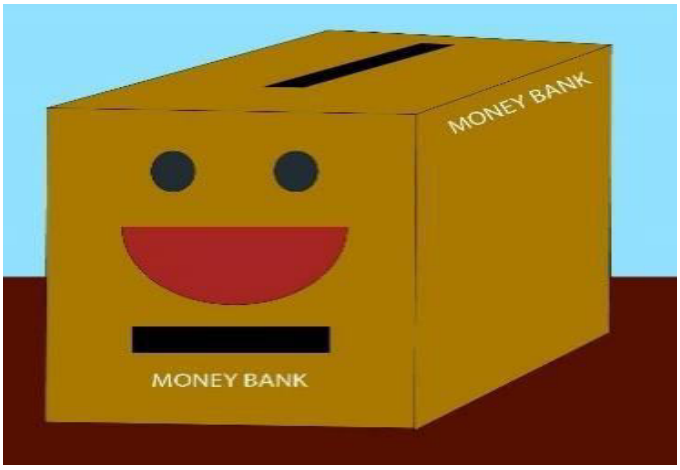

PIGGY BANK

RESOURCES - https://pin.it/r0Zyak4wV - CART

https://pin.it/4aNBIDYkX - TANK

ENGLISH

Unseen passage –

1.

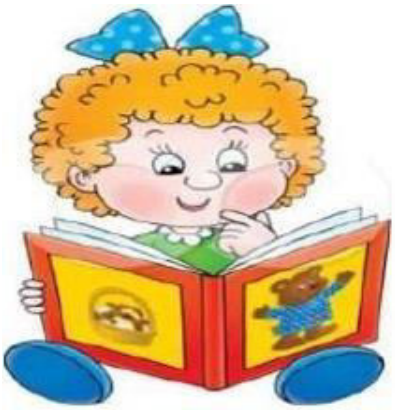

Read this passage carefully.

Aarti is Manu's best friend. She is getting ready to go to Manu's birthday party in the evening. She bought a big book of stories as a birthday gift for Manu. Aarti wants to wrap it in red paper. She knows that red is Manu's favourite colour. She can't find any red paper. Aarti looks sadly at her mother. Mother told her to wrap the gift in her red scarf. Aarti was delighted!

Now answer the following questions from the above passage:

a. Who is Manu's best friend?

_____

b. Where is Aarti going in the evening?

_____

_____

c. What gift did Aarti buy for Manu?

_____

d. Which is Manu's favourite colour?

_____

e. Change the gender of the following. Choose the word from the passage:

Father: _____

f. Choose any one common and one proper noun form the passage.

Common Noun: _____ Proper Noun: _____

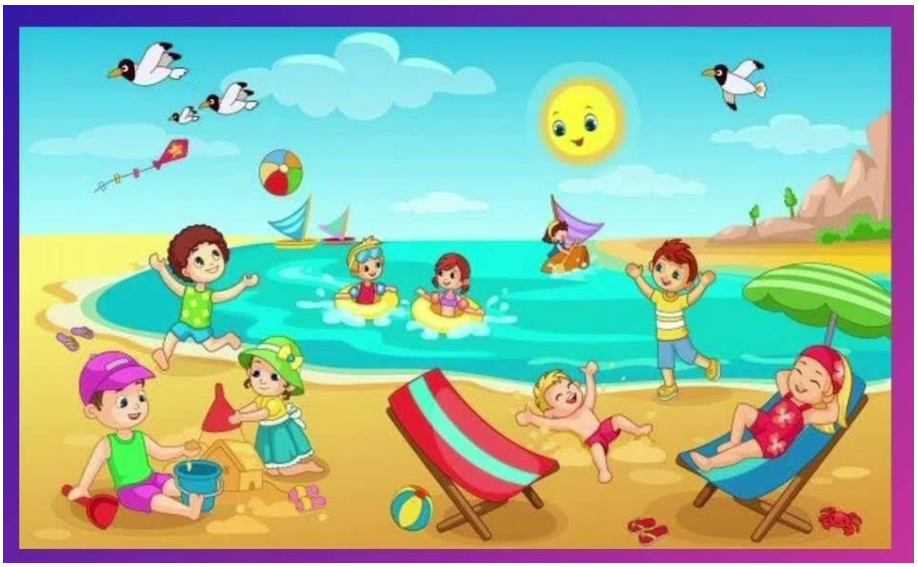

PICTURE DESCRIPTION

Describe the above picture with the help of clue words.

(Birds, boat, sun, kite, girls, boys)

_____

_____

_____

_____

_____

_____

_____

_____

ENGLISH LITERATURE

(1) Write the meaning and make the sentences for the given word.

a. fun: _____

b. shiny_____

c. dash_____

d. wagging_____

(2) Answer the following questions from your text books.

a. What fall on Aditi's head when she was playing?

_____

b. What happened when Babbloo blow the biggest bubble ?

_____

c. Where was Rani going?

_____

d. What do you do before crossing the street ?

_____

_____

ENGLISH GRAMMAR

(1) Change the Gender:

Male	Female	Male	Female
Uncle		Grandfather	
Brother		Prince	
Father		Boy	
Son		Cow	
King		Peacock	
Duck		Tiger	

(2) Change the following words from singular into plural.

a. Tax _____ b. Chilly _____

c. Wife _____ c. Peach _____

d. Key _____ d. Foot _____

e. City _____ e. River _____

(3) Underline the common noun and circle the proper noun.

a. Hockey is my favourite sport.

b. India is a big country.

c. The Nile is the largest river.

d. Akbar was a great king.

e. Mr Mehta is a kind man.

(4) Read these sentences and write S for statement or Q for questions in the blanks.

a. How old are you _____

b. My sister writes with a red pen _____

c. Who is singing _____

d. The baby is crying loudly _____

(5) Rearrange the following words to make meaningful sentences.

a. are They rope jumping

_____

b. see I read a cap

_____

c. is Who on the sleeping bed

_____

d. you sport like do

_____

_____

(6) Arrange these words in alphabetical order.

a. green yellow red black pink

_____ _____ _____ _____ _____

b. foot knee toe hip chin

_____ _____ _____ _____ _____

c. tip top turn tap tear

_____ _____ _____ _____ _____

(7) Fill in the blanks with appropriate collective nouns used for the following given pictures. Clues are given in the hint box:

Hint box

flock, caravan, pride, school, swarm,
pack , litter, army , herd, brood

1. Ants _____	6. Fish _____
2. Cows _____	7. Bees _____
3. Chickens _____	8. Sheep _____
4. Wolves _____	9. Lions _____
5. Kittens _____	10. Camels _____

6. ACTIVITY

(1) Choose any story book from the list given below and read it during your summer vacation.

Suggested books:

- Beauty and the Beast
- Hansel and Gretel
- The Little Mermaid
- The Monkey and the String of Pearls
- Snow White and the Seven Dwarf

(2) Choose your favourite amongst them and answer the following.

1. Name of the book _____

2. Name of the author _____

3. I like the book because _____

4. The story is about _____

5. My favourite character of the story _____

7.

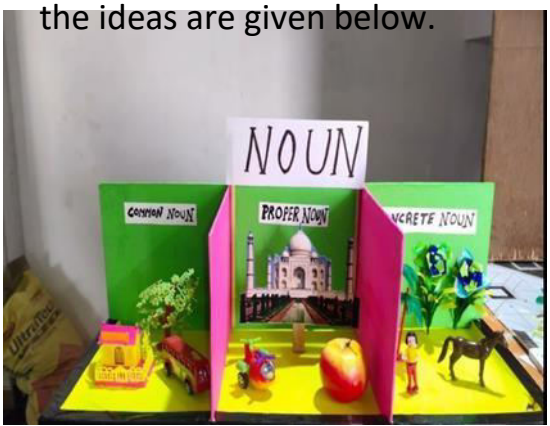

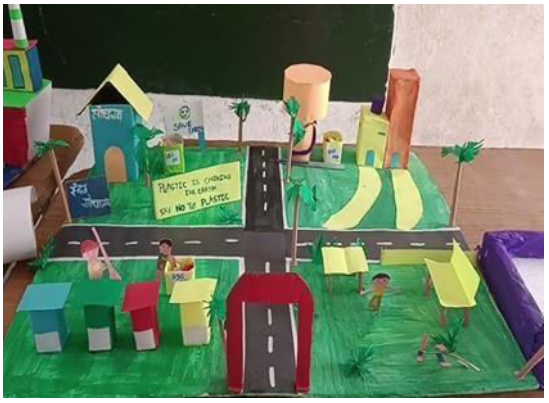

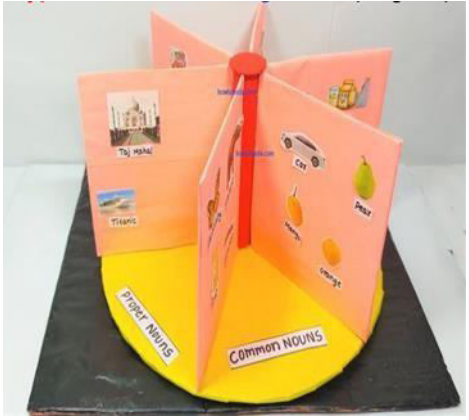

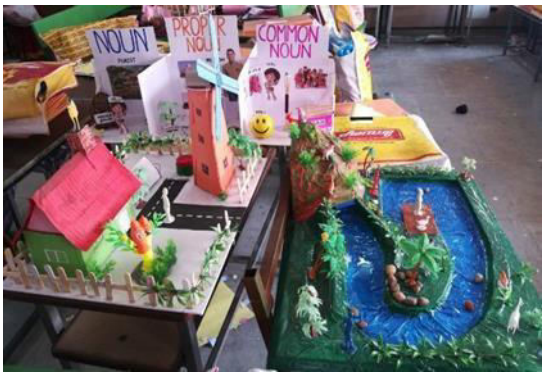

Make a beautiful project related to common noun and proper noun. Some of the ideas are given below.

MATH
WORKSHEET-1

Q1. Given below are the numbers from 21 to 31.

21, 22, 23, 24, 25, 26, 27, 28, 29, 30, 31

i. Encircle every fifth number starting from 21.

ii. Which number is the 7th in the sequence starting from 21?

Q2. Write the numbers in numerals:

i. Twenty nine: _____

ii. 7 hundreds 2 tens and three: _____

Q3. How many digits are there in the following numbers? Write complete word:

i. 10 : _____

ii. 1000: _____

iii. 999 : _____

Q4. Find the number obtained by adding one (1) to each of the following.

i. 99 _____

ii. 1000 _____

iii. 101 _____

Q5.Write the expanded form of the following.

i.579 _____

ii. 974 _____

Q6. Put the appropriate sign > or < in between the two given numbers:

i. 789 _____ 987

ii. 999_____ 99

Q7. Add the following numbers:

(i) 85
+14
_____
_____

(ii) 385
+534
_____
_____

(iii) 84
+89
_____
_____

WORKSHEET-2

Q1. Find the sum.

i) 887 + 965 = _____

ii) 268 + 956 = _____

iii) 74 + 267 = _____

iv) 482 + 658 = _____

v) 773 + 389 = _____

vi) 624 + 498 = _____

Q2. Find the product of the following numbers:

i. 6 × 5 = ____

ii. 5 × 5 = ____

iii. 7 × 5 = ____

iv. 8 × 5 = ____

v. 1 × 5 = ____

vi. 2 × 5 = ____

vii. 2 × 10 = ____

viii. 4 × 10 = ____

ix. 6 × 10 = ____

x. 7 × 10 = ____

Q3. Find the difference in the following numbers.

6 9 14 ~~7~~ ~~0~~ ~~4~~ −2 5 6 4 4 8	3 4 1 −1 6 3	6 3 5 −2 4 7
6 0 7 −3 7 9	8 0 3 −4 5 6	9 0 4 −4 9 5
5 1 0 −3 7 3	5 3 1 −3 6 7	9 6 2 −3 8 9
7 4 5 −4 6 7	8 2 3 −6 4 5	5 5 5 −4 8 7
4 1 0 −3 6 2	9 2 6 −8 9 5	5 6 8 −1 2 9

Q5. Identify the place value of the underlined digit in each of the given numbers.

154 _____

345 _____

647 _____

541 _____

447 _____

897 _____

254 _____

347 _____

Worksheet 3

Q.1 find the missing numbers

i. 677 _____ = 675

ii. 855 _____ = 855

iii. ---------- 1 = 998

iv. 655 + _____ = 655

v. 200 + 50 = _____

vi. _____- 244 = 0

Q2. Write the following numbers in words.

i. 78 _____

ii. 52 _____

iii. 502 _____

iv. 798 _____

v. 105 _____

Worksheet-4

Q1. Write the following numbers in ascending/increasing order.

i. 48, 75, 32, 68, 48, 58

_____

ii. 72, 84, 43, 100, 32, 99

_____

Q2. Write in decreasing order.

i. 92, 48, 85, 62, 39, 100

_____

ii. 14, 98, 76, 85, 45, 68

_____

Q3. Look at the numbers carefully and add > or < sign appropriately in the blank space.

i. 60+7 _____ 48

ii. 33 + 1 _____ 27

iii. 46+2 _____ 53

iv. 88 _____ 82 -2

v. 74 _____ 99

vi. 11+4 _____ 6+11

Q4. Learn tables of 2 to 12 and write them in your rough notebook.

ACTIVITY (1)
MATHEMATICS MAGICAL FUN!!!!

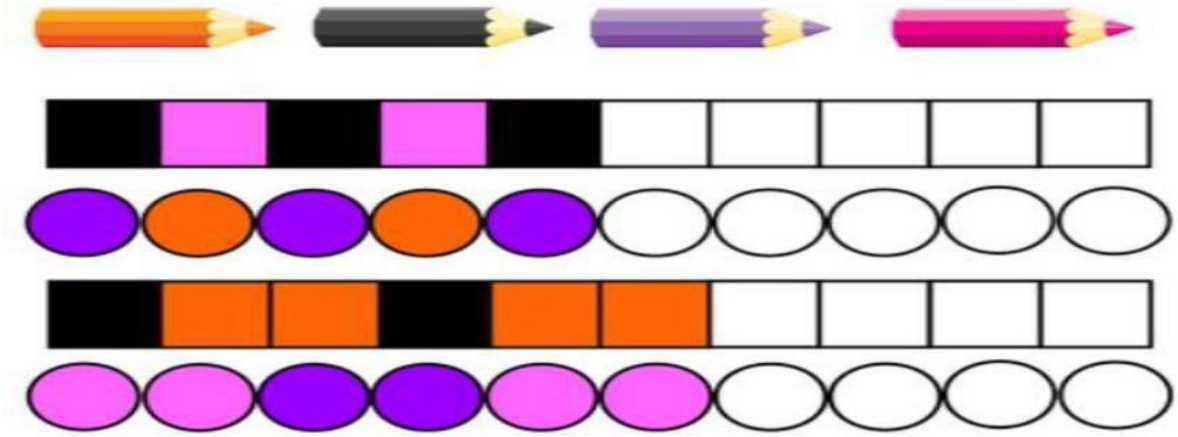

Activity; Prepare atleast two patterns on any of the below given format.

i) Picture pattern

ii) Number pattern

iii) Shape pattern

iv) Colour pattern

ACTIVITY (2)

FAMILY BIRTHDAYS

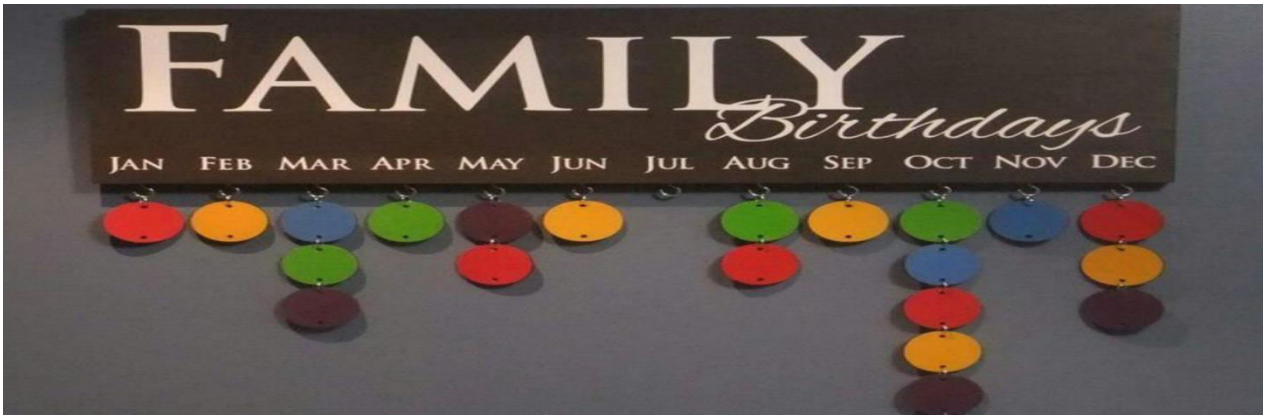

In a scrapbook, record the birthdays of your family members in ascending order of age. That means start with the youngest member. Also, include pictures of each family member.

E.V.S WORKSHEET-1

ACTIVITY RELATED TO ACADEMICS

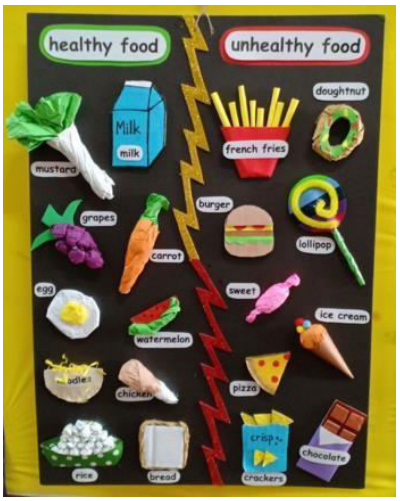

ACTIVITY – 1

- Paste pictures of healthy and unhealthy food on a Chart paper creatively. An example has been given below for your reference.

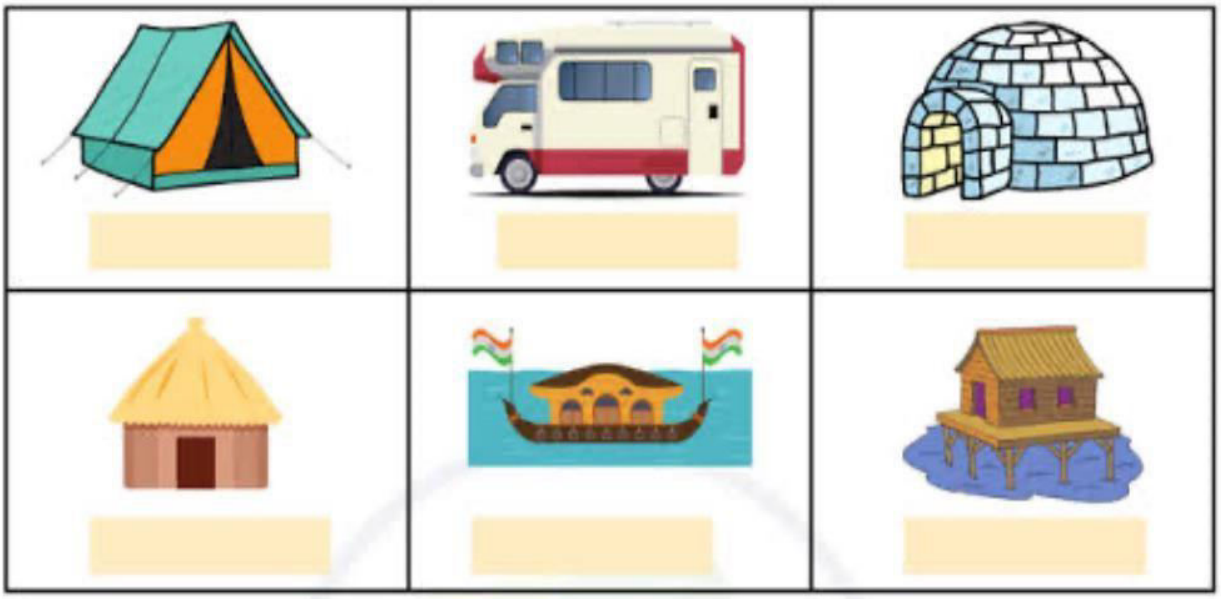

ACTIVITY – 2

- **Identify the different types of houses and write their names**

ACTIVITY – 3

Write 5 lines on 'My House' also mention the kind of house you live in

1 _____

2 _____

3 _____

4 _____

5 _____

WORKSHEET-2

Activity 1:

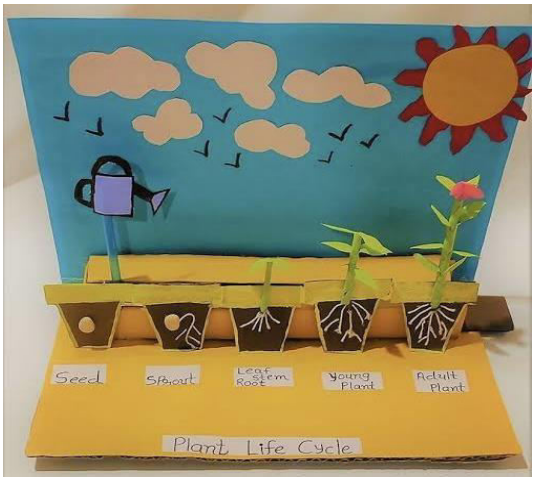

- Create a model of a plant life cycle that includes its various stages.

(**Roll no.01 to 12)**
For your reference

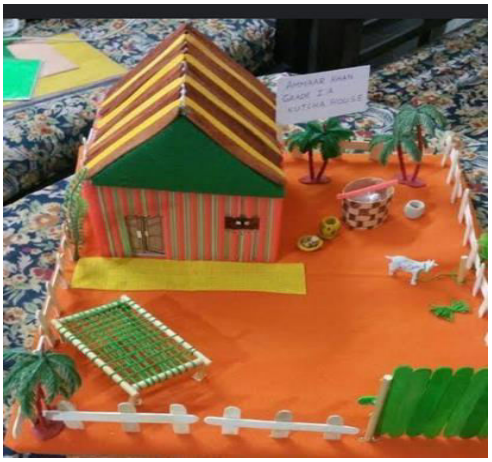

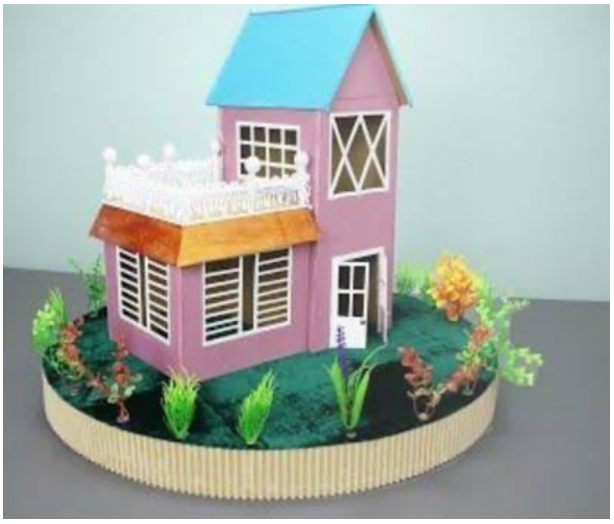

- Make a model on Kuccha house.**(Roll no.13 to 25)**

For your reference

Worksheet- 3

Make your own balanced diet chart.

• Plan your menu for breakfast, lunch, and dinner for one week in your scrapbook.

For the reference:

DAYS	BREAKFAST	LUNCH	DINNER
DAY-1			
DAY-2			
DAY-3			
DAY-4			
DAY-5			
DAY-6			
DAY-7			

LEARNING PART

A. Write the answers for the given questions from the text book.

1. From where we get food?

Ans. _____

2. How does the heart help us?

Ans. _____

_____

3. What is a joint family?

Ans. _____

_____

4. Give any two examples of Protective food?

Ans. _____

5. Who are vegetarian?

Ans. _____

6. Why do we need food?

Ans. _____

_____

7. What is family?

Ans. _____

8. Name any four food items you like the most?

Ans. _____

B. Fill in the blanks with the correct answer.

1. This is the way we _____up. (grow/crawl)

2. Food gives us _____to work. (love/energy)

3. _____gives shapes to our body. (muscles/bones)

4. _____is situated in the middle of the chest.(lungs/heart)

5. We eat three major _____in a day. (water/meal)

COMPUTER

Q1. Answer the following questions.

1.Write the names of any two places where computers are used.

_____

2.Name any two output devices.

_____

_____

Q2. Look at the pictures and write what are they doing on a computer?

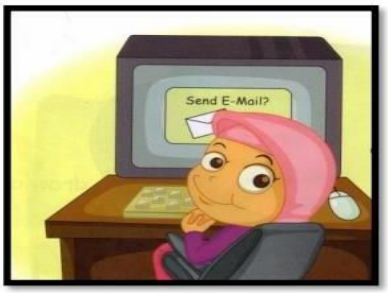

A. .....

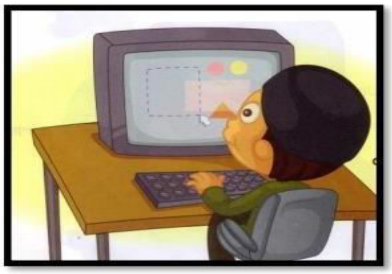

B. .....

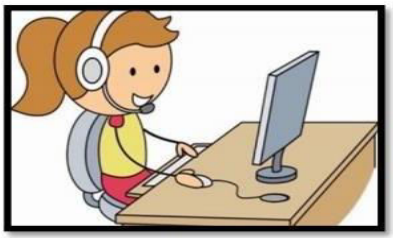

C. .....

Q3.

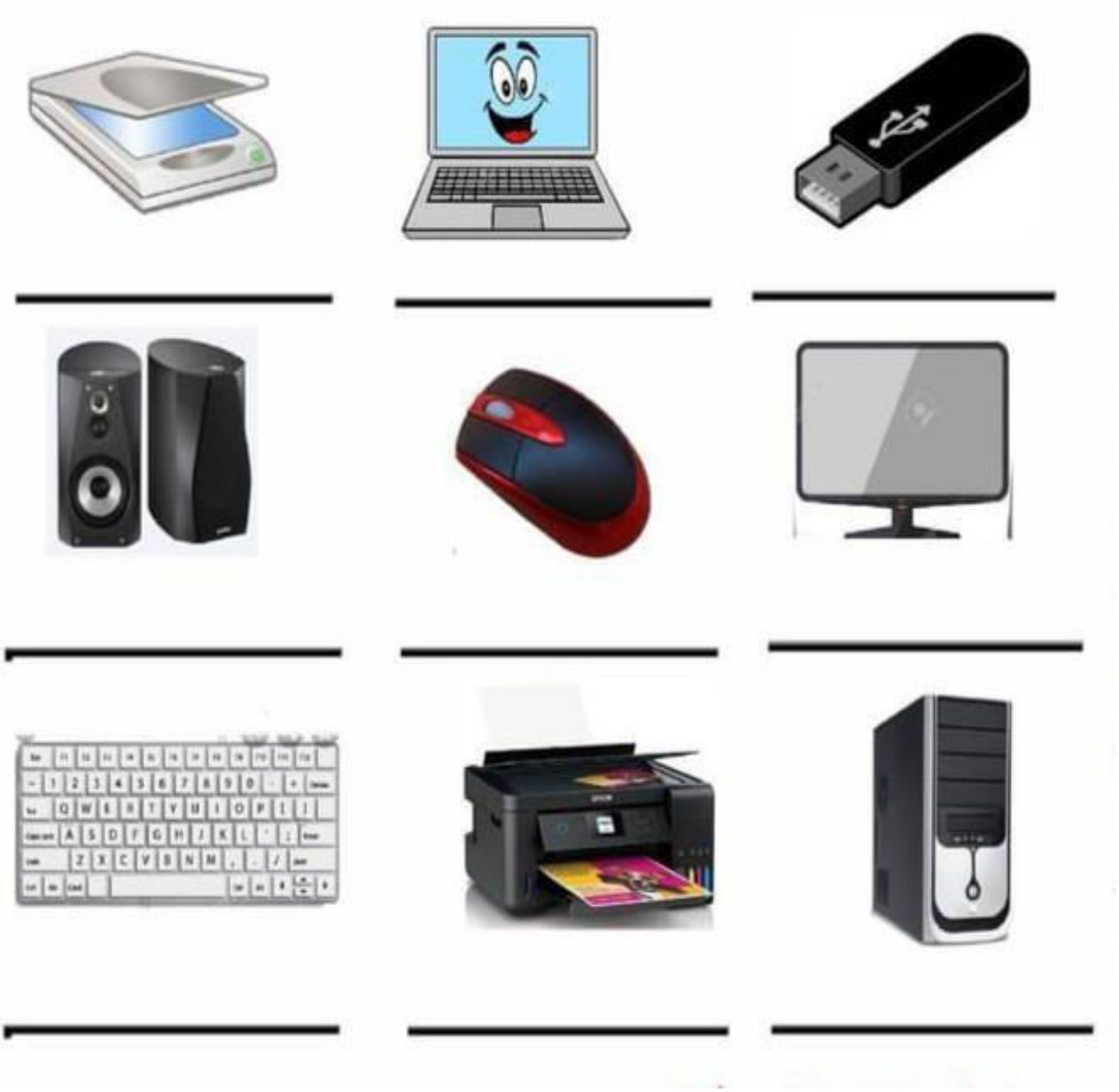

Write the names of the objects given below.

Activity 1 :

Collect pictures of different parts of Computer - Keyboard, Mouse, CPU, Printer etc. and paste it in your scarp book.

Activity 2 :
Diagram: Draw the parts of computer and label it on A3 size sheet.

संज्ञा

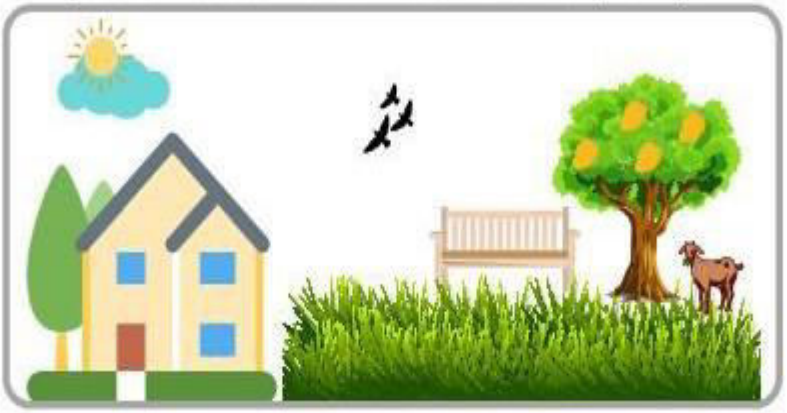

चित्र को ध्यान से देखकर खाली स्थान भरो।

(बकरी बादल आम पक्षी बेंच खिड़कियाँ)

- आकाश में तीन..... उड़ रहे हैं।
- चित्र में .....का एक पेड़ है।
- पेड़ के पास एक..... रखी है।
- सूरज..... के पीछे छिप गया है।
- घर में तीन नीले रंग की.....है।
- चित्र में.....घास खा रही है।

लिंग बदलिए

छात्र -

धोबी -

हाथी -

क्षत्रिय -

शिक्षक -

वृद्ध -

कवि -

गायक -

मुर्गा -

चूहा -

वृद्धा	चूहिया	मुर्गी	गायिका
हथिनी	कवयित्री	क्षत्राणी	धोबिन
शिक्षिका	छात्रा		

"Praise the Lord!"

Psalm 136:1

Days until Summer